Όνομα _____. Τάξη _____

1)	4 – 3 = __	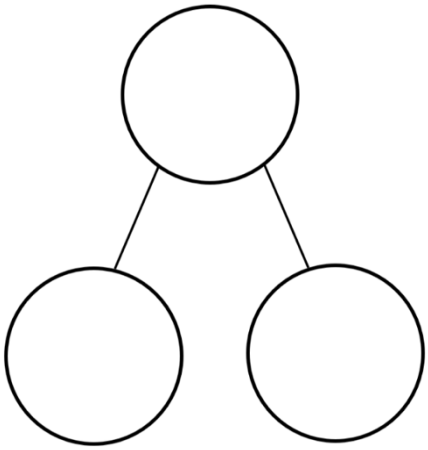
2)	10 – 7 = __	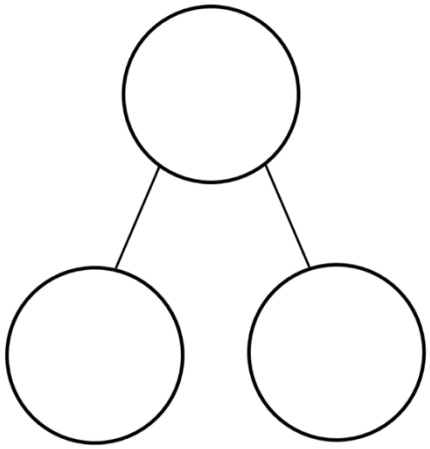
3)	8 – 4 = __	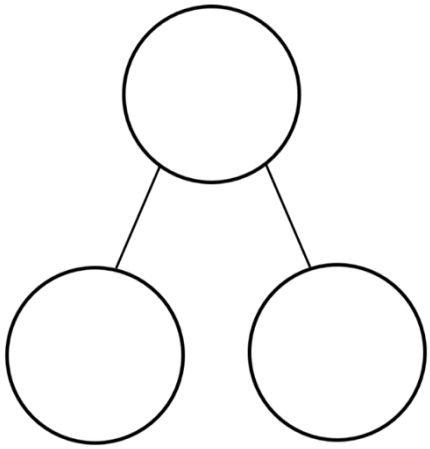

© 2023. This work is licensed under an Attribution-NonCommercial-NoDerivatives Creative Commons CC BY-NC-ND 4.0. License.
Daryai-Hansen Petra (*et al.*) (2023), *CLIL in languages other than English – Successful transitions across educational stages*, Council of Europe (European Centre for Modern Languages), Graz, available at www.ecml.at/CLILLOTEtransitions.

4)	10 – 8 = __	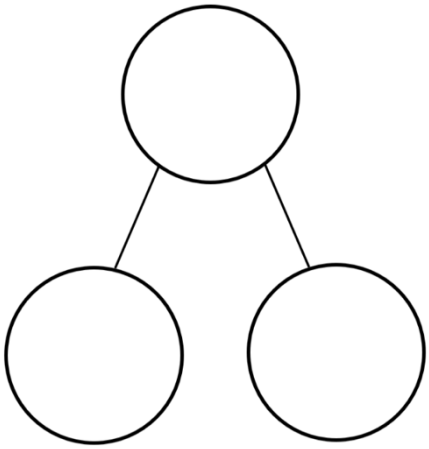
5)	10 – 9 = __	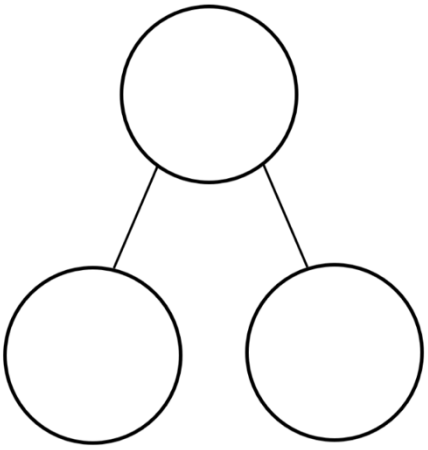
6)	10 – 3 = __	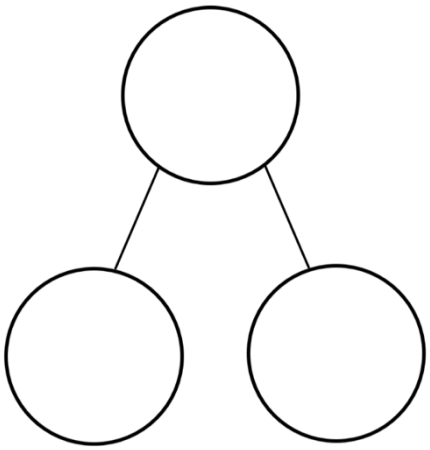